SIMPLYkinder

Created by Rediscovered Families for Simply Kinder

The following product was created by Rediscovered Families for Simply Kinder. You have permission to use it with your children or students at home, in a classroom, or other educational setting.

Copying any part of this product and placing it on the internet in any form is strictly forbidden and is a violation of the Digital Millennium Copyright Act (DMCA).

Graphics provided by

WHIMSY CLIPS

Butterfly Puzzler

Suzie saw 4 butterflies and Peter saw 3 butterflies. How many butterflies did they see together?

Use the butterflies to solve the problem

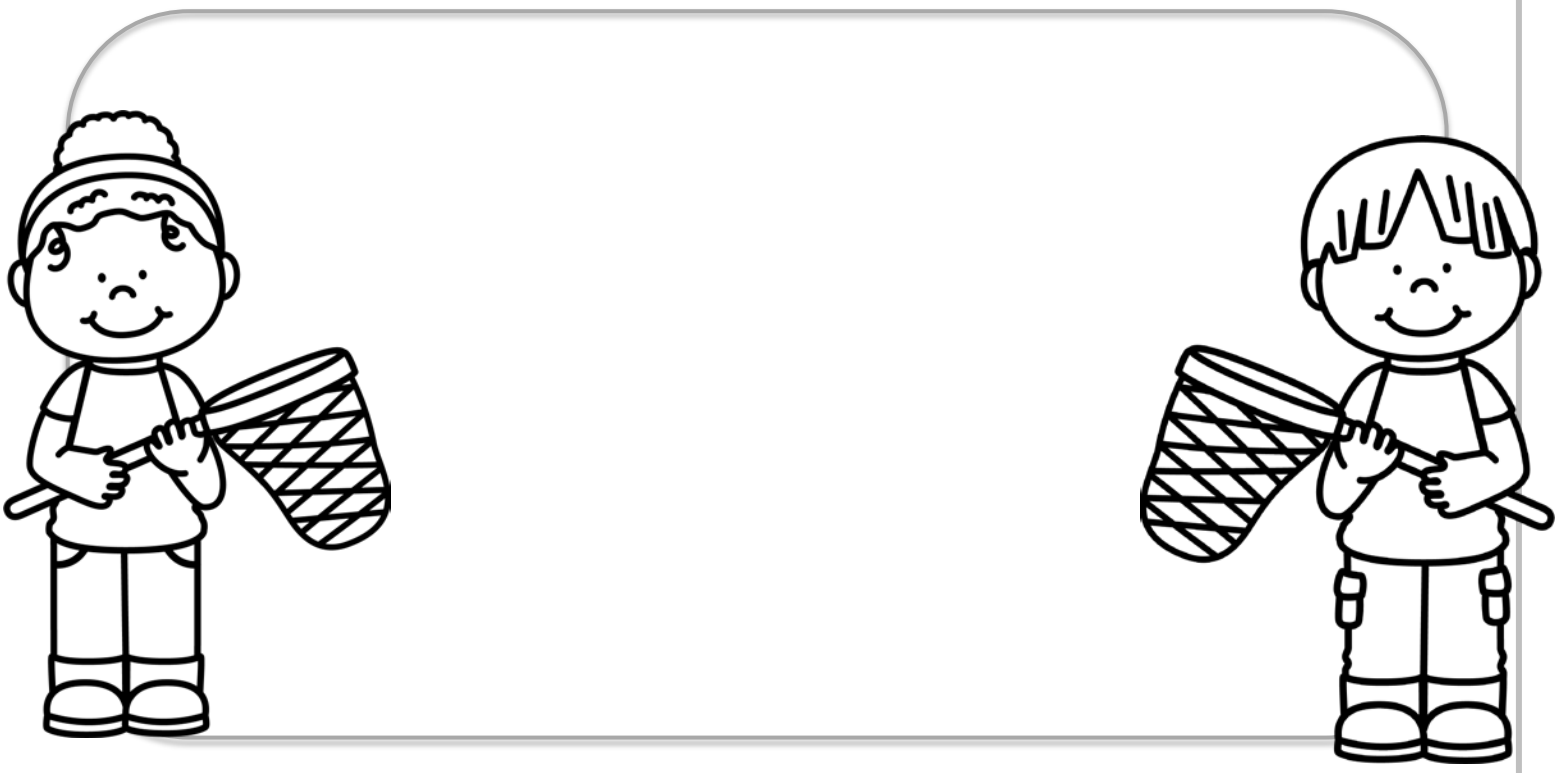

Use the number line to solve the problem

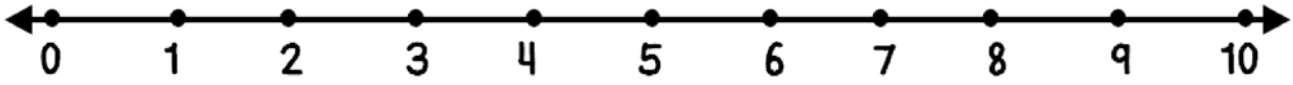

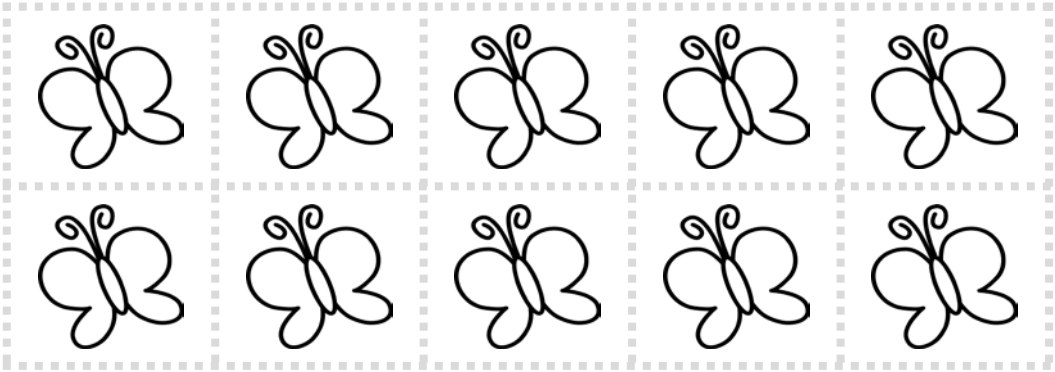

Write the number sentence to solve the problem

_____ + _____ =

Bird Brainteaser

There were 2 birds on the branch, then 2 more birds landed on the branch.
How many birds are on the branch?

Use the birds to solve the problem

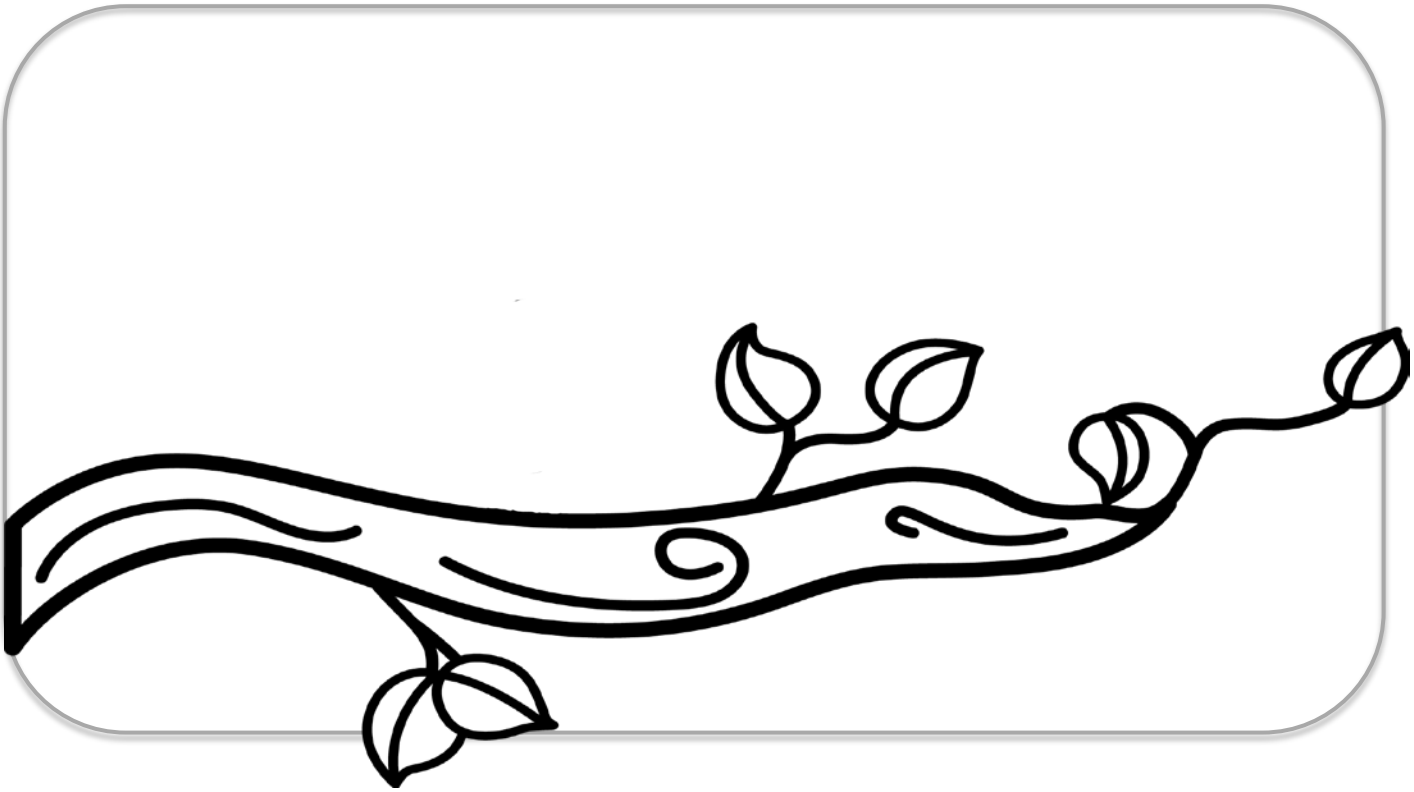

Use the number line to solve the problem

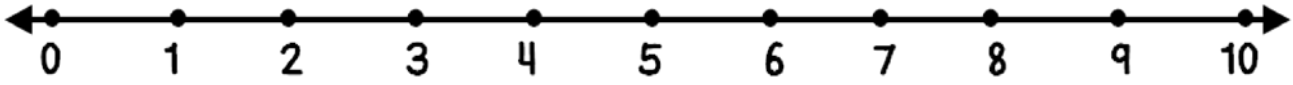

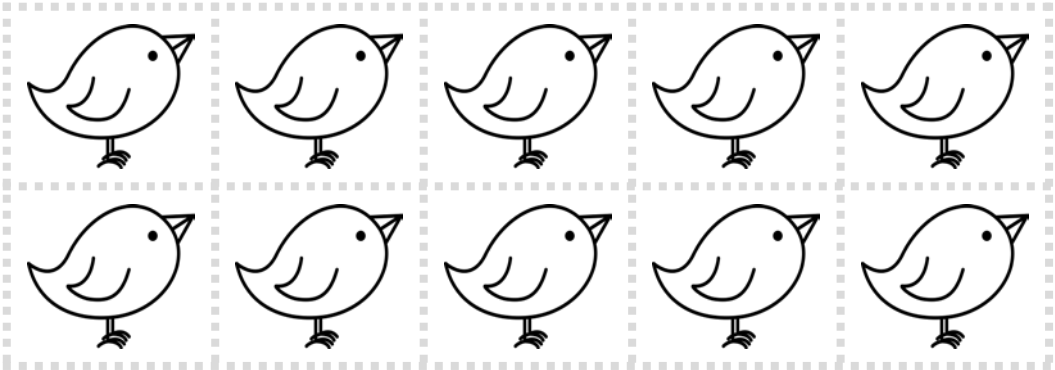

Write the number sentence to solve the problem

_____ + _____ =

Frog Challenge

There were 6 frogs at the pond, then 2 frogs hopped away. How many frogs are left at the pond?

Use the frogs to solve the problem

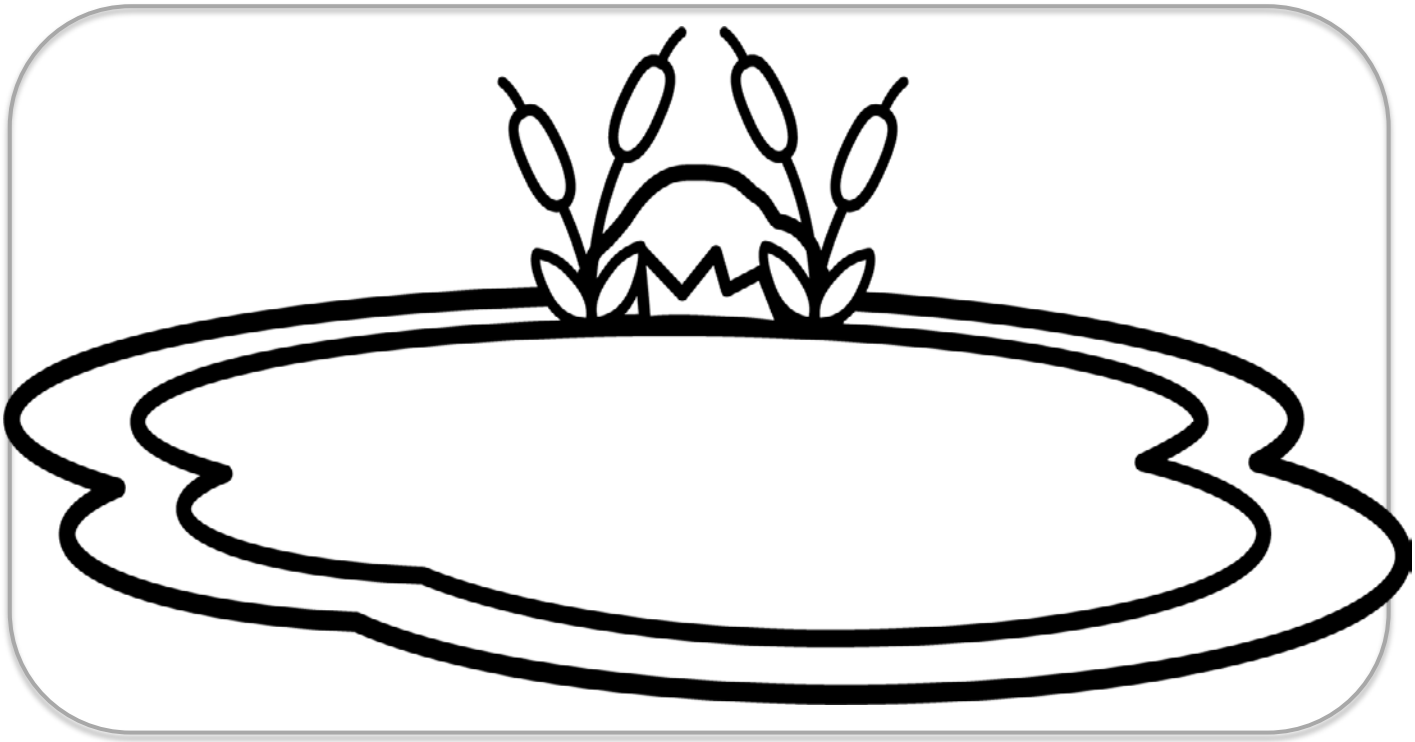

Use the number line to solve the problem

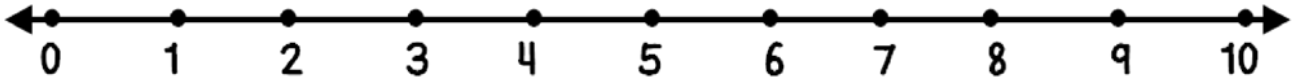

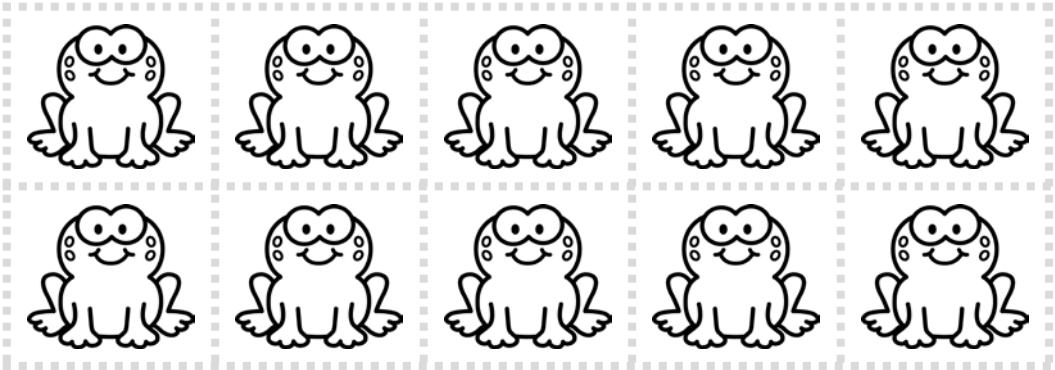

Write the number sentence to solve the problem

_____ - _____ =

Flower Puzzle

Kristen grew 8 flowers. 6 of her flowers were red and the rest were yellow. How many flowers were yellow?

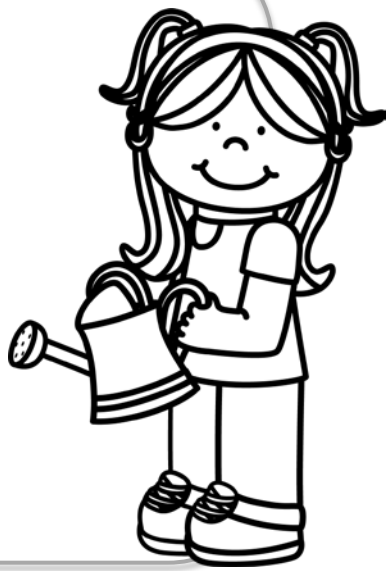

Use the flowers to solve the problem

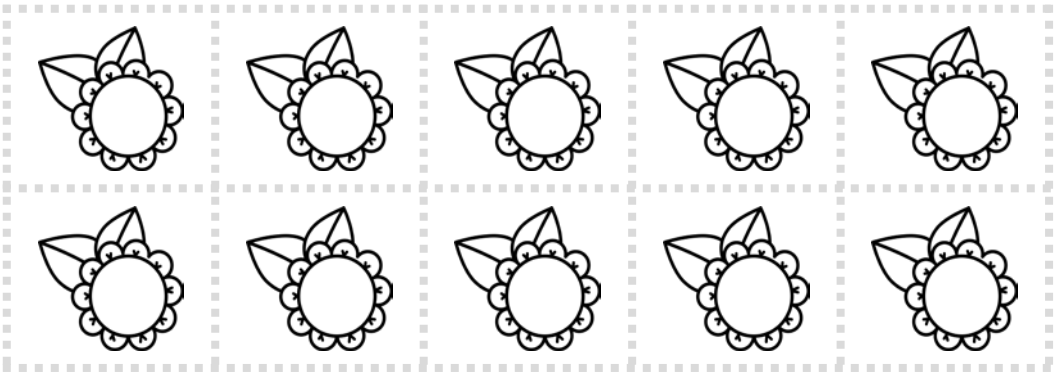

Use the ten frame to solve the problem and then write the number sentence

_____ + _____ =

Write your own puzzle

_____

_____

Use the _____to solve the problem

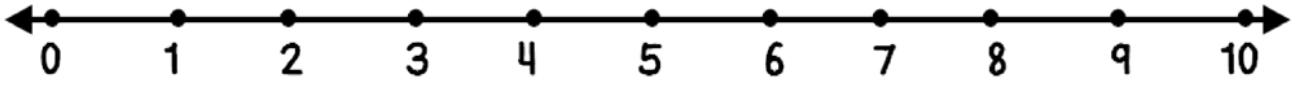

Use the number line to solve the problem

Write the number sentence to solve the problem

_____ _____ =